Piecewise Functions Practice

Evaluate the function for the given value of x.

$f(x) = \begin{cases} 3, & \text{if } x \le 0 \\ 2, & \text{if } x > 0 \end{cases}$ $\quad g(x) = \begin{cases} x + 5, & \text{if } x \le 3 \\ 2x - 1, & \text{if } x > 3 \end{cases}$ $\quad h(x) = \begin{cases} \frac{1}{2}x - 4, & \text{if } x \le -2 \\ 3 - 2x, & \text{if } x > -2 \end{cases}$

1. $f(2)$ **2.** $f(-4)$ **3.** $f(0)$ **4.** $f\left(\frac{1}{2}\right)$

5. $g(7)$ **6.** $g(0)$ **7.** $g(-1)$ **8.** $g(3)$

9. $h(-4)$ **10.** $h(-2)$ **11.** $h(-1)$ **12.** $h(6)$

Match the piecewise function with its graph.

13. $f(x) = \begin{cases} x - 4, & \text{if } x \le 1 \\ 3x, & \text{if } x > 1 \end{cases}$ **14.** $f(x) = \begin{cases} x + 4, & \text{if } x \le 0 \\ 2x + 4, & \text{if } x > 0 \end{cases}$ **15.** $f(x) = \begin{cases} 3x - 2, & \text{if } x \le 1 \\ x + 2, & \text{if } x > 1 \end{cases}$

16. $f(x) = \begin{cases} 2x + 3, & \text{if } x \ge 0 \\ x + 4, & \text{if } x < 0 \end{cases}$ **17.** $f(x) = \begin{cases} 3x - 1, & \text{if } x \ge -1 \\ -5, & \text{if } x < -1 \end{cases}$ **18.** $f(x) = \begin{cases} -3x - 1, & \text{if } x \le 1 \\ -5, & \text{if } x > 1 \end{cases}$

A.
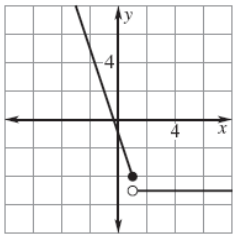

B.
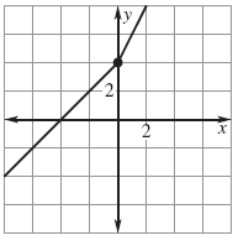

C.
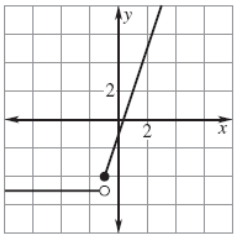

D.
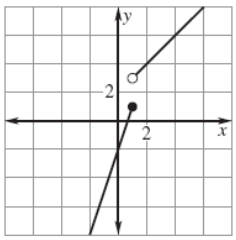

E.
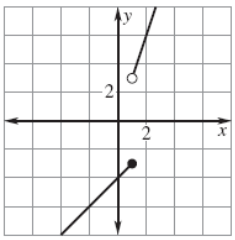

F.
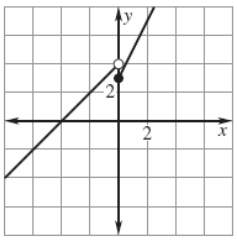

Graph the function.

19.

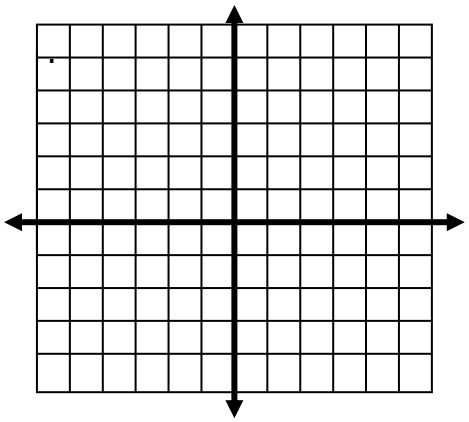

$f(x) = \begin{cases} x + 3, & \text{if } x \le 0 \\ 2x, & \text{if } x > 0 \end{cases}$

20.

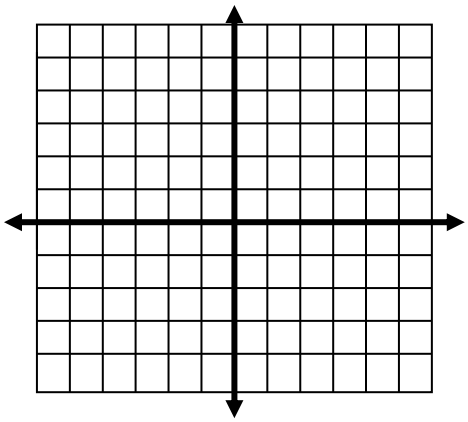

$f(x) = \begin{cases} x + 1, & \text{if } x < 0 \\ -x + 1, & \text{if } 0 \le x \le 2 \\ x - 1, & \text{if } x > 2 \end{cases}$

21.

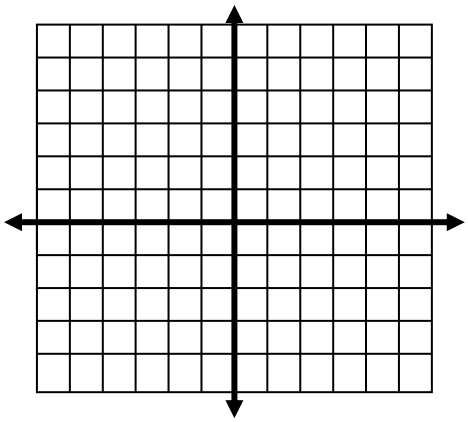

$f(x) = \begin{cases} 2, & \text{if } x \le -3 \\ -1, & \text{if } -3 < x < 3 \\ 3, & \text{if } x \ge 3 \end{cases}$